INDIAN SCHOOL AL WADI AL KABIR 2022 -23

Class: IX	SUBJECT: COMPUTER SCIENCE	
Holiday Homework	TOPIC : Scratch Programming	Date of submission 16/08/2022

Exceute the below blocks and find the output and write in the notebook.

1)

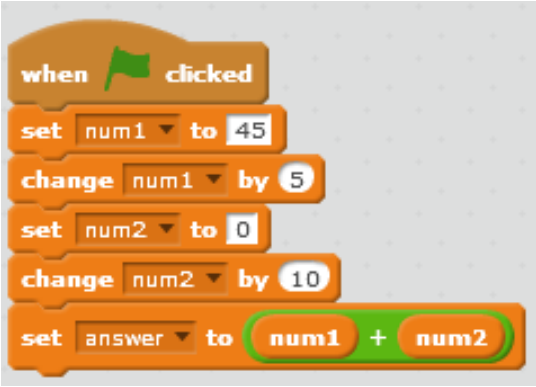

In this block of code, what will be the value of the answer variable.

2)

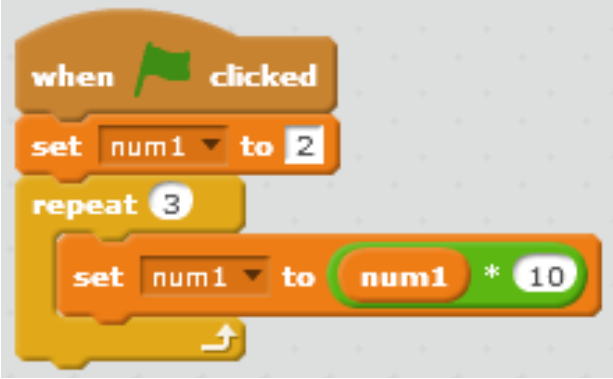

In this block of code, what will be the value of the num1 variable.

3)

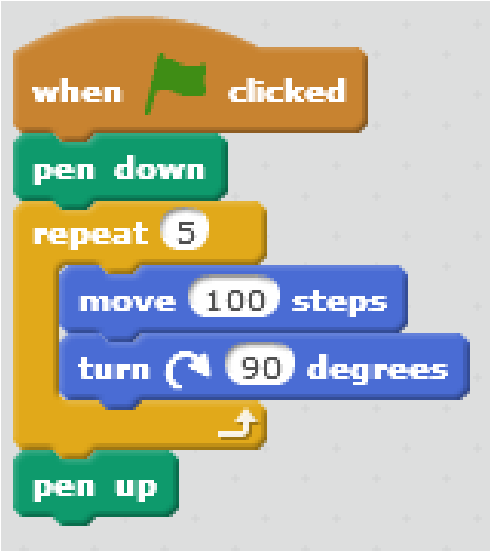

What shape will this block of code make?

a) Square b) Pentagon c) Triangle d) Hexagon

4)

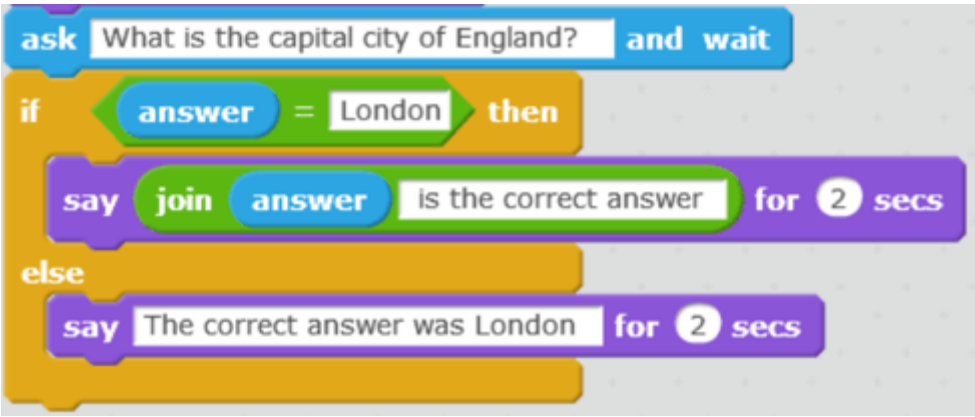

What would be the output if you type in 'Manchester' as the answer?

5)

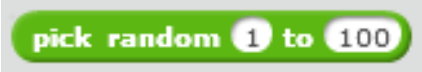

What does this block of code do

NOTE: Write the output in the note book